Madeline

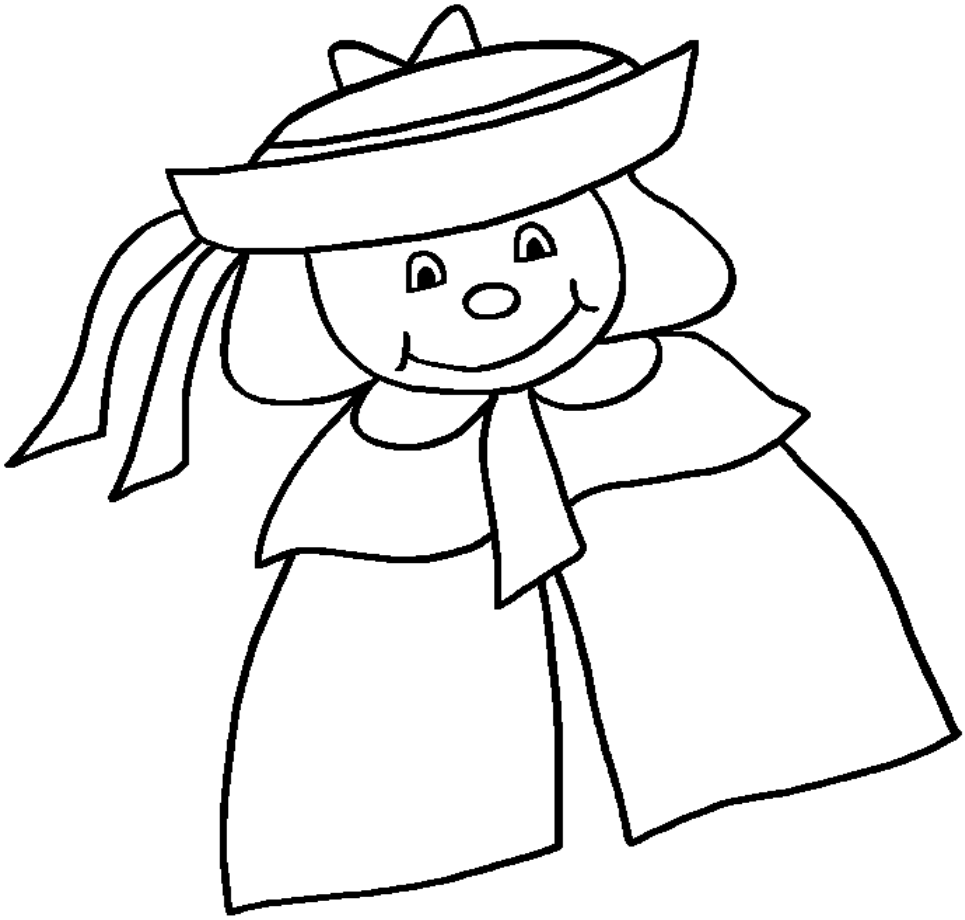

LoveTwoTeach

Created for Teachers' Bags, Books, and Beyond by lovetwoteach.com

Directions: Use the pictures to create patterns.

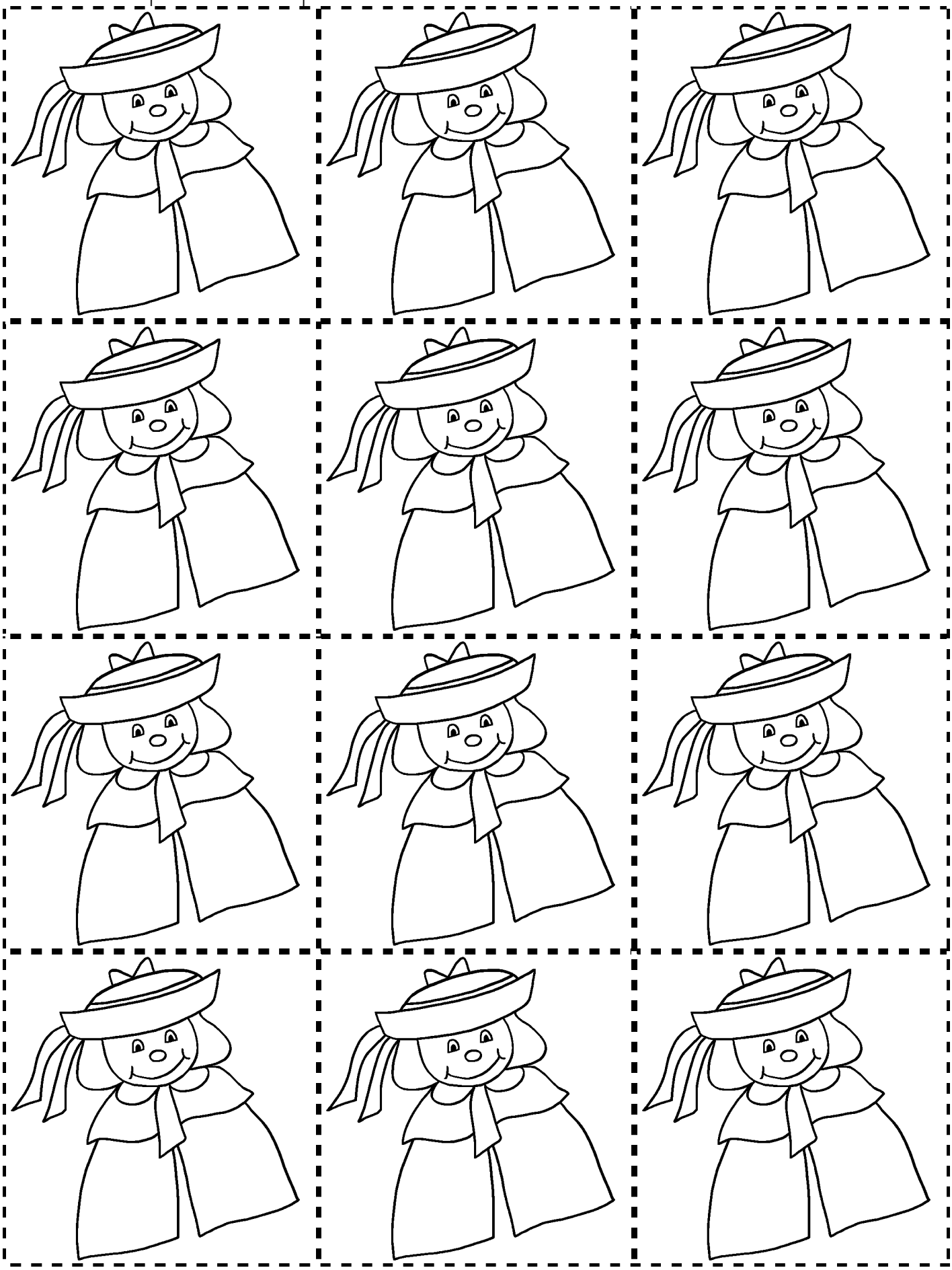

Created for Teachers' Bags, Books, and Beyond by lovetwoteach.com

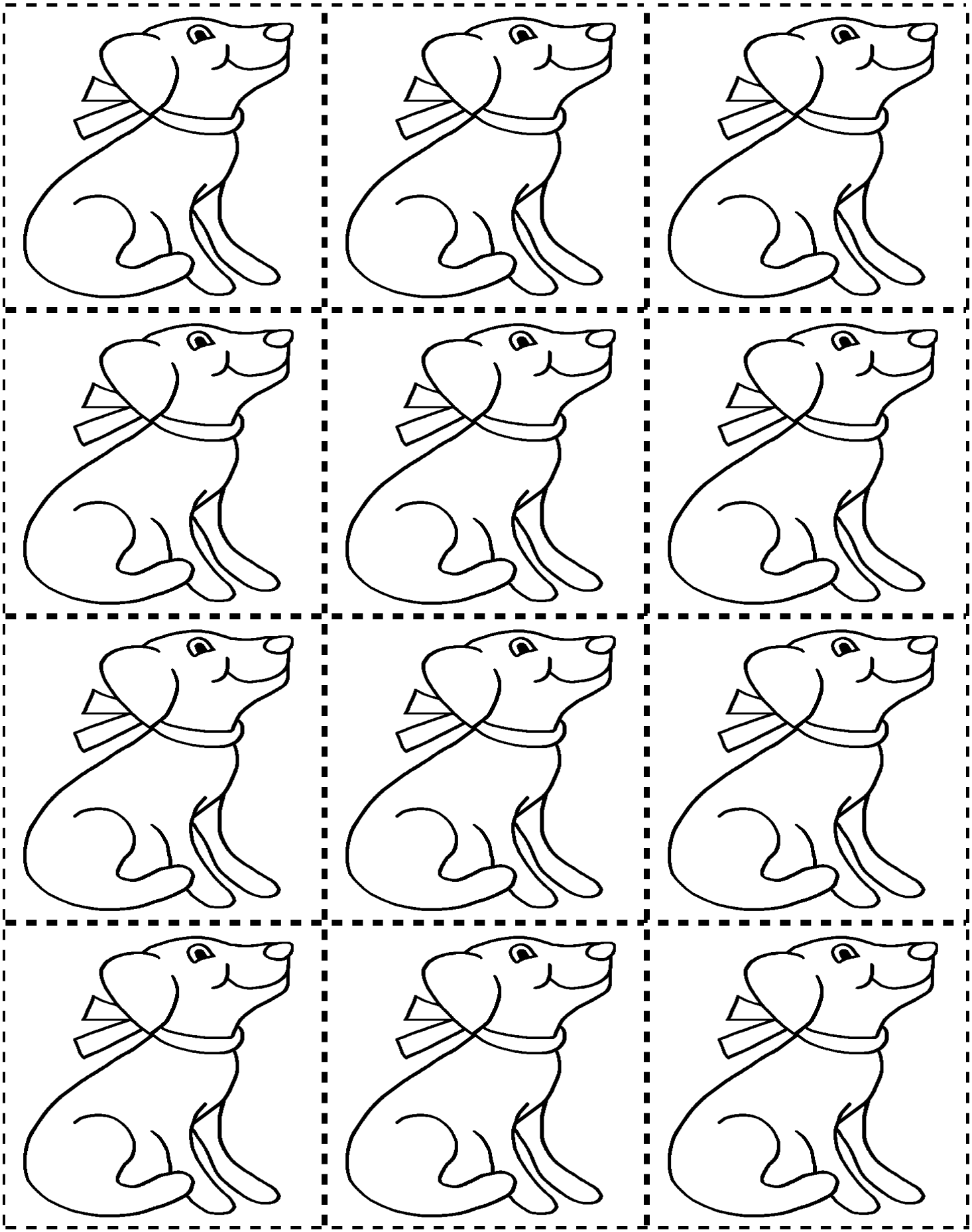

Created for Teachers' Bags, Books, and Beyond by lovetwoteach.com

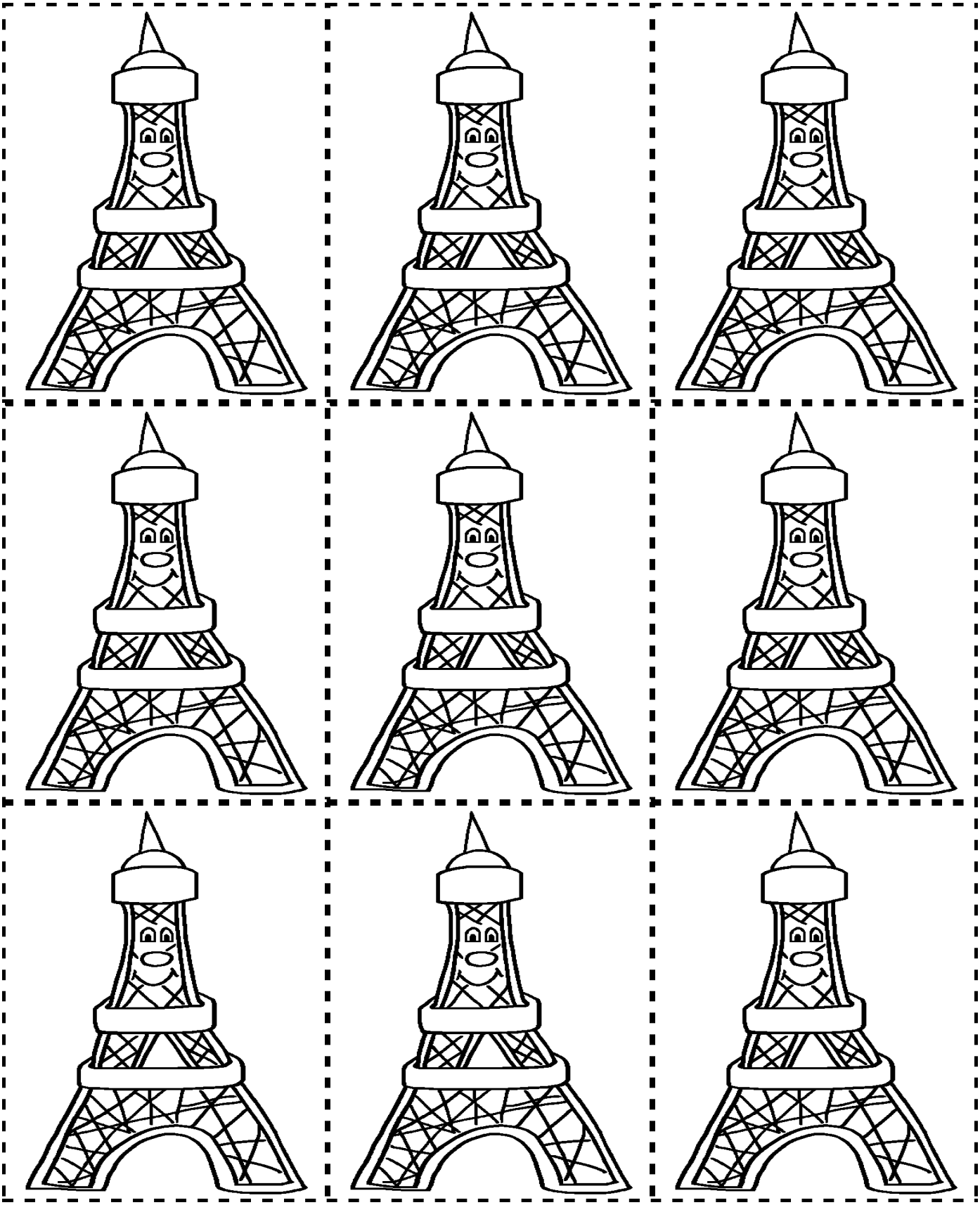

Created for Teachers' Bags, Books, and Beyond by lovetwoteach.com

What Do You See?

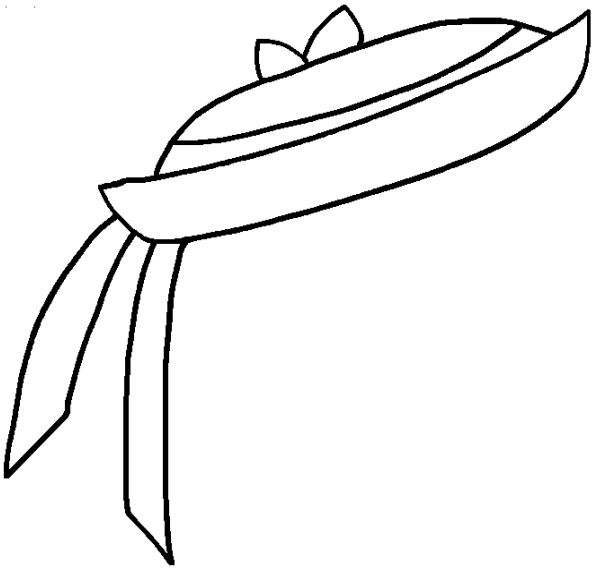

By: _____

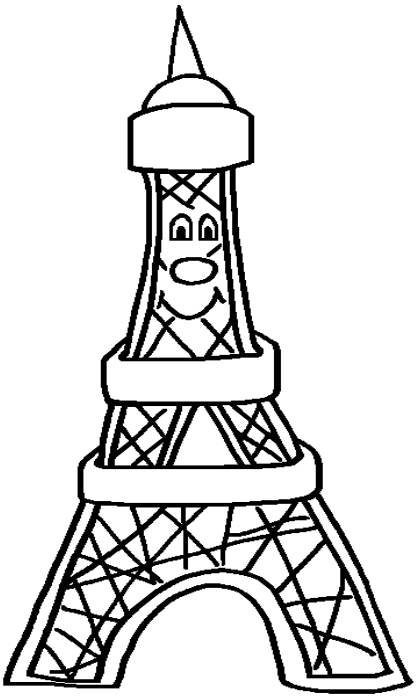

I see the Eiffel tower.

Created for Teachers' Bags, Books, and Beyond by lovetwoteach.com

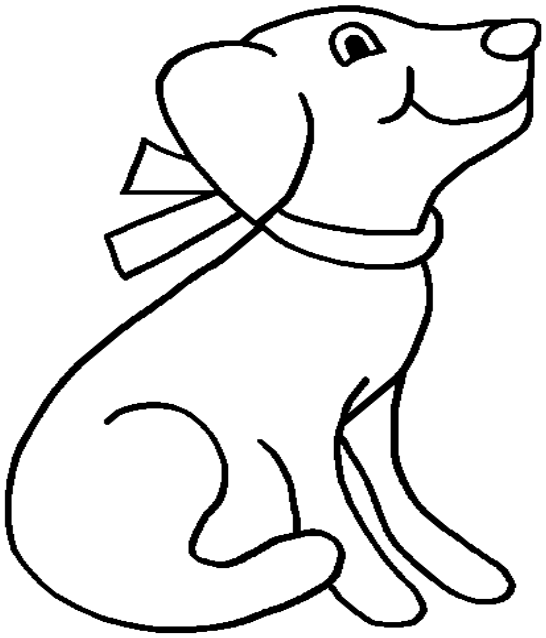

I see Genevieve.

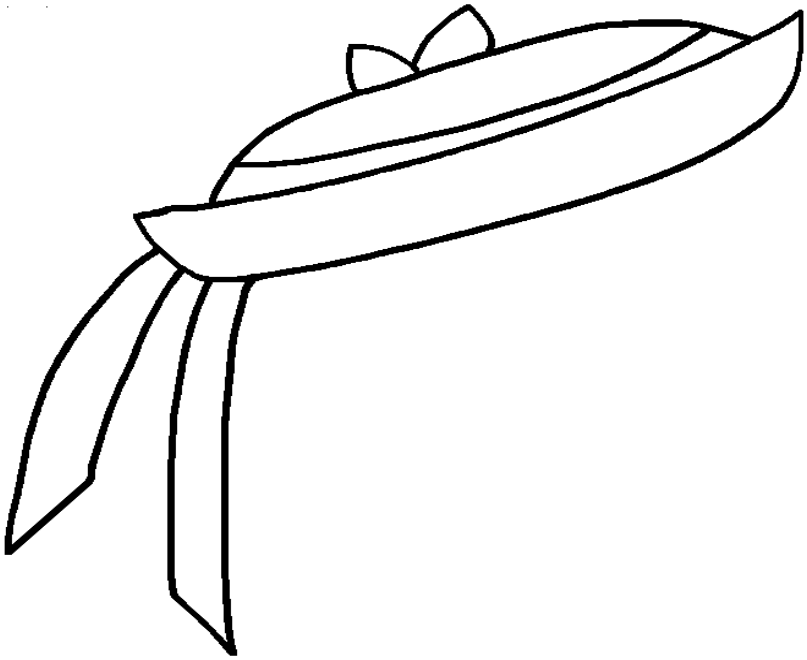

I see a yellow hat.

Created for Teachers' Bags, Books, and Beyond by lovetwoteach.com

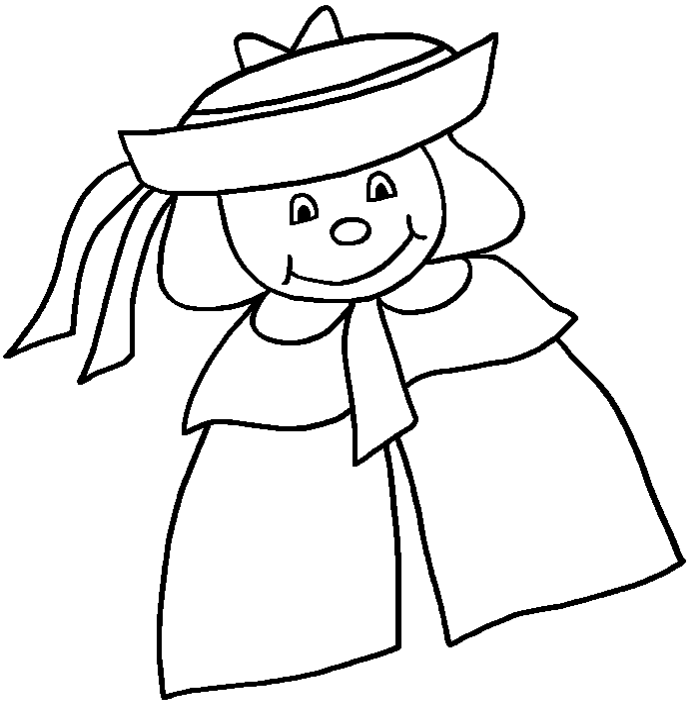

I see Madeline.

Name: _____

Addition Facts

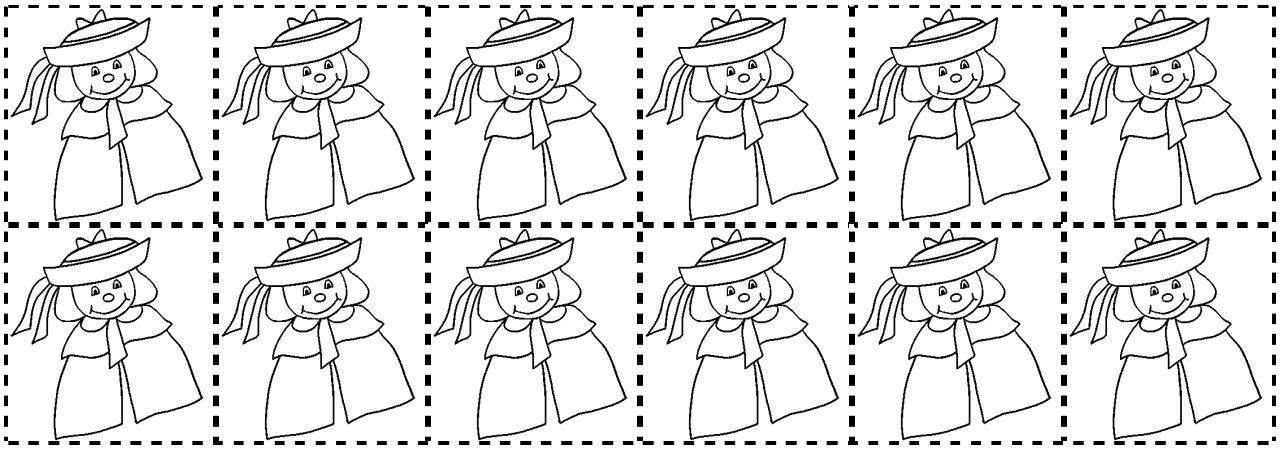

Cut out Madeline to help you find the answers!

3 + 5 =	6 + 1 =	6 + 3 =
2 + 2 =	6 + 5 =	9 + 3 =
5 + 4 =	9+ 2 =	8 + 1 =
3 + 2 =	7 + 3 =	9 + 1 =
2 + 5 =	4 + 3 =	2 + 1 =

Created for Teachers' Bags, Books, and Beyond by lovetwoteach.com

Name: _____ Date: _____

Draw the hands on the clock to match the time.

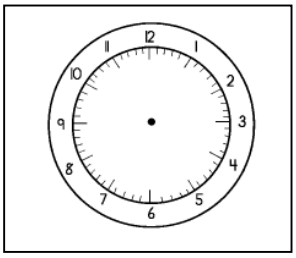

12:00

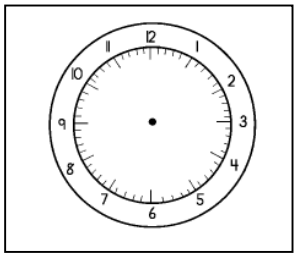

3:00

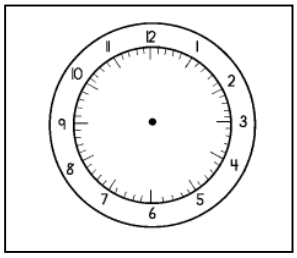

8:00

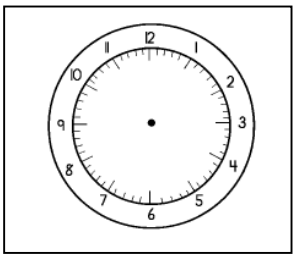

9:00

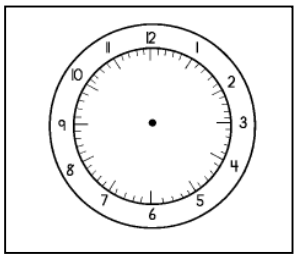

2:00

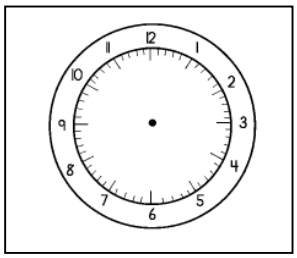

1:00

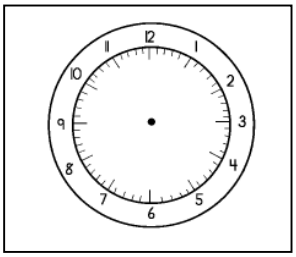

4:00

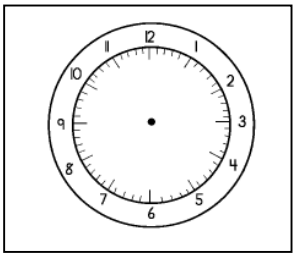

7:00

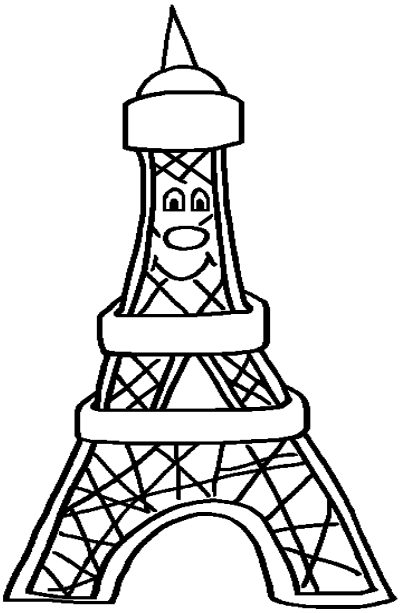

Created for Teachers' Bags, Books, and Beyond by lovetwoteach.com

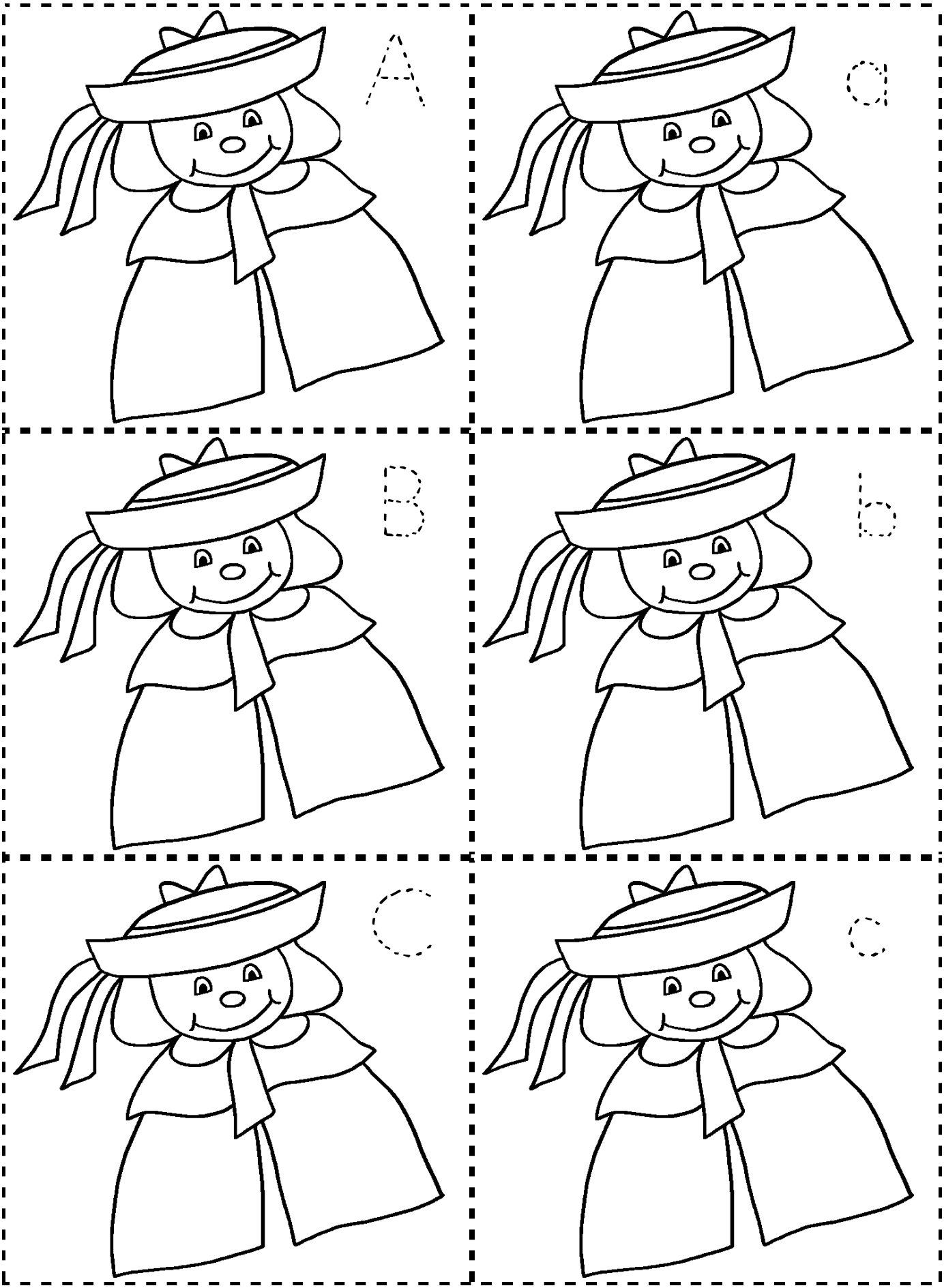

Created for Teachers' Bags, Books, and Beyond by lovetwoteach.com

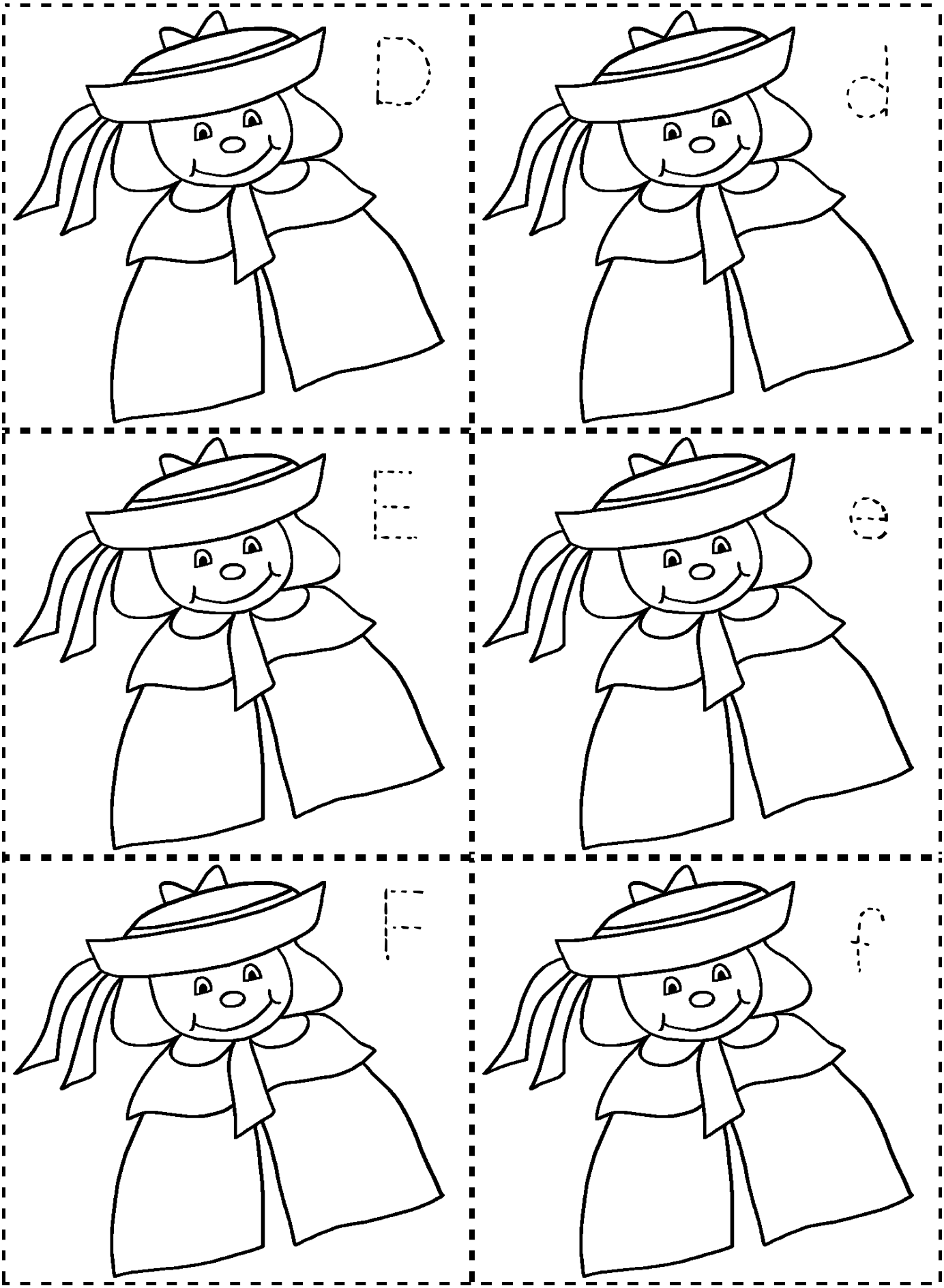

Created for Teachers' Bags, Books, and Beyond by lovetwoteach.com

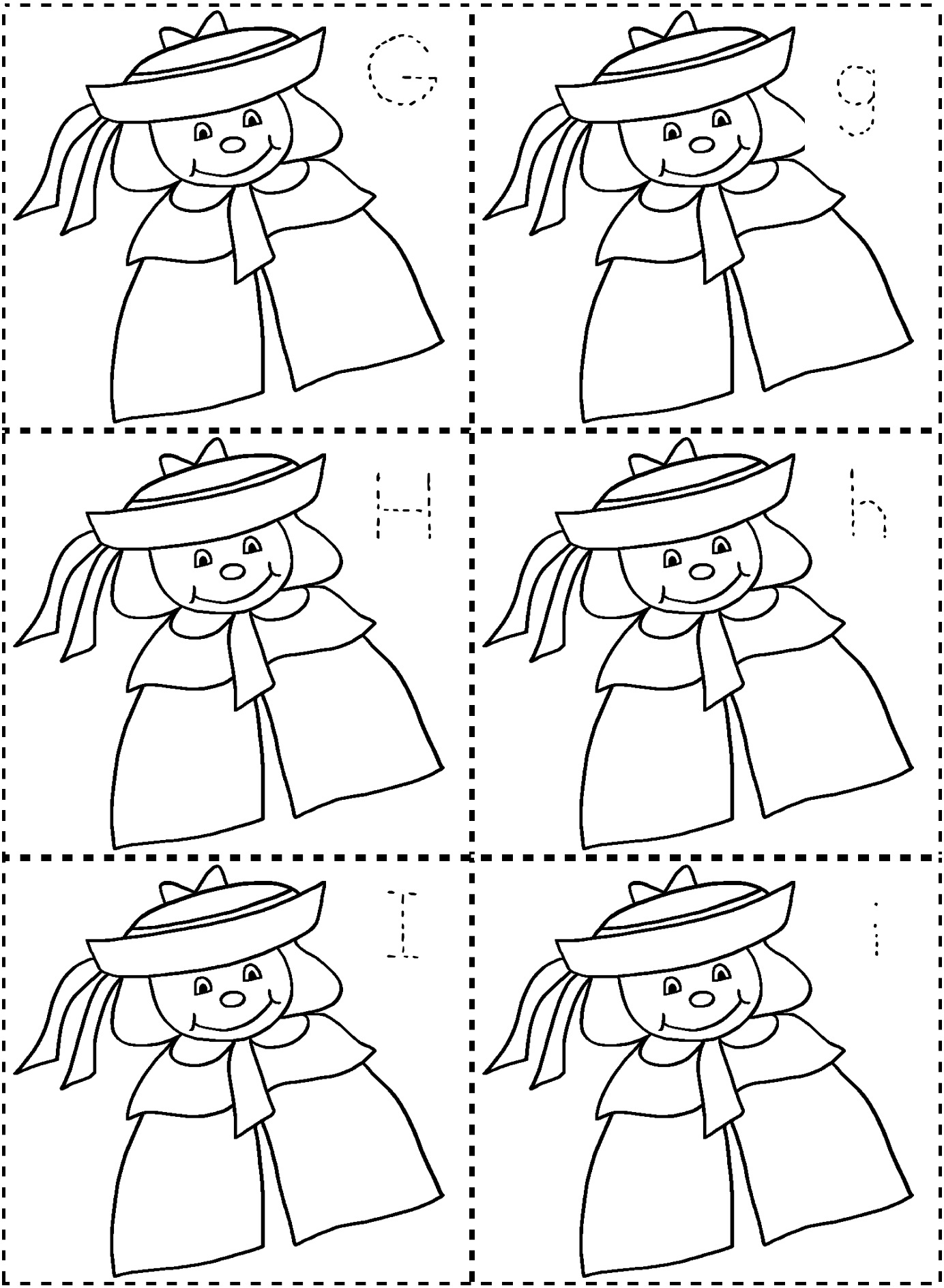

Created for Teachers' Bags, Books, and Beyond by lovetwoteach.com

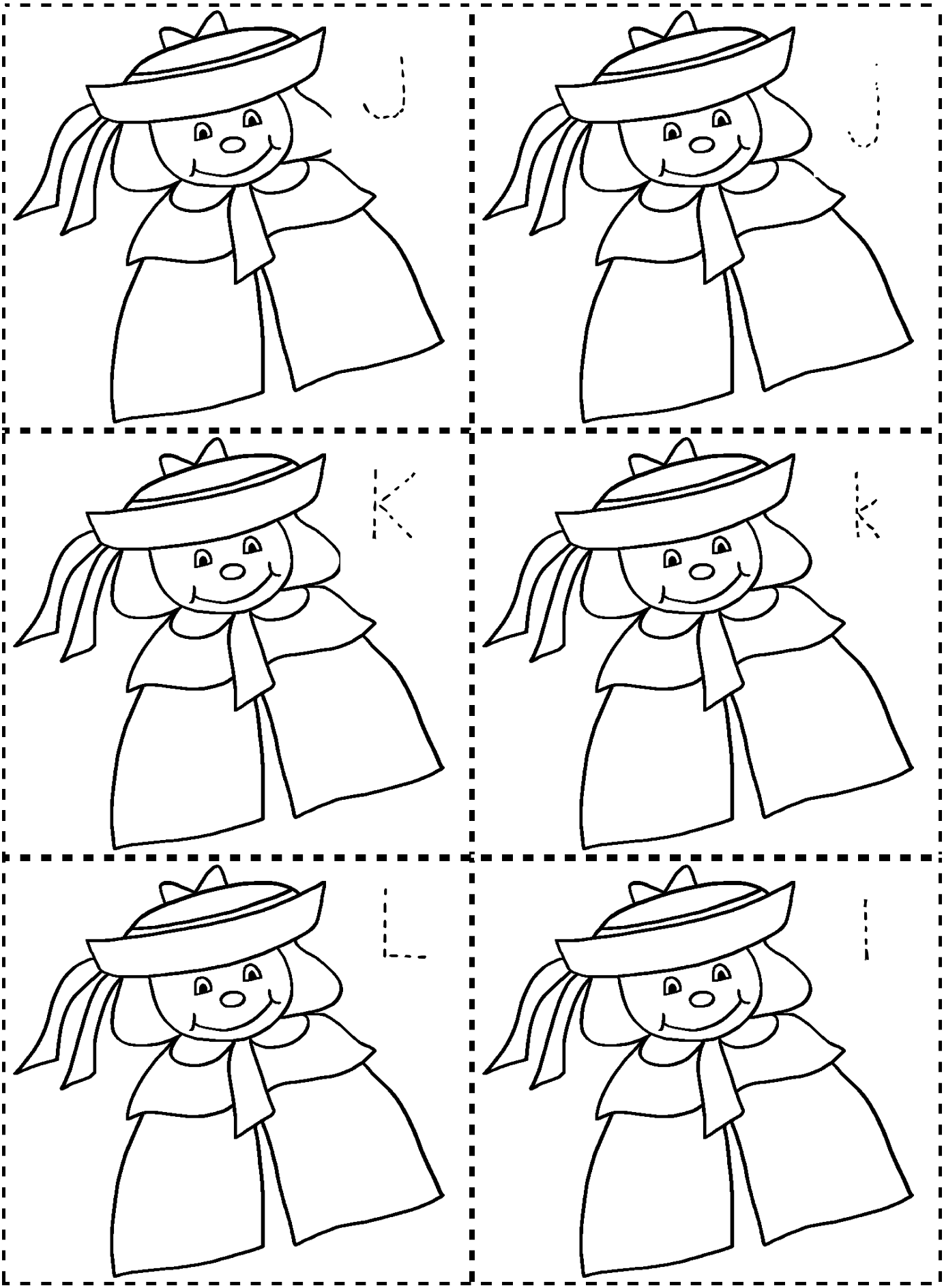

Created for Teachers' Bags, Books, and Beyond by lovetwoteach.com

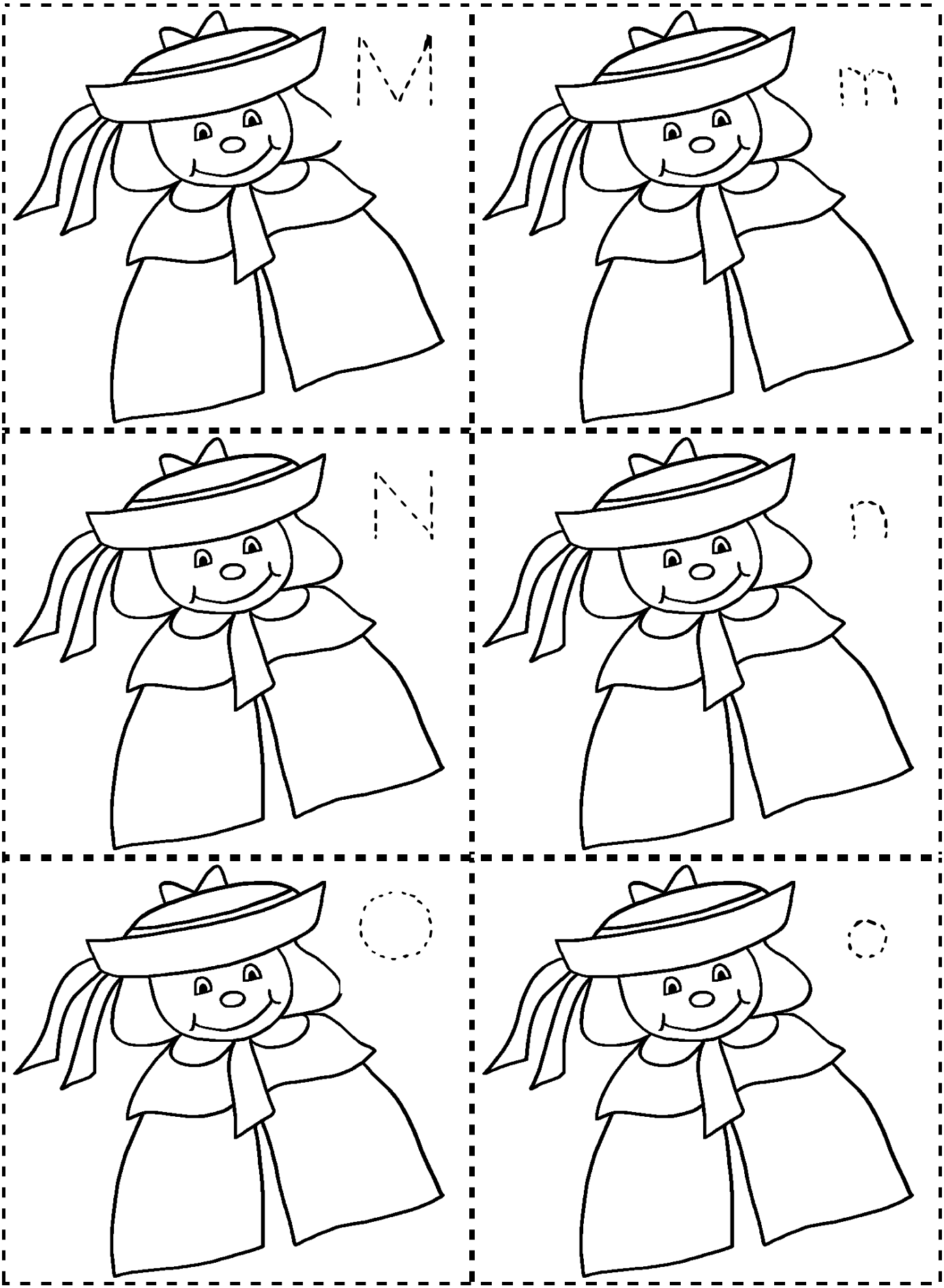

Created for Teachers' Bags, Books, and Beyond by lovetwoteach.com

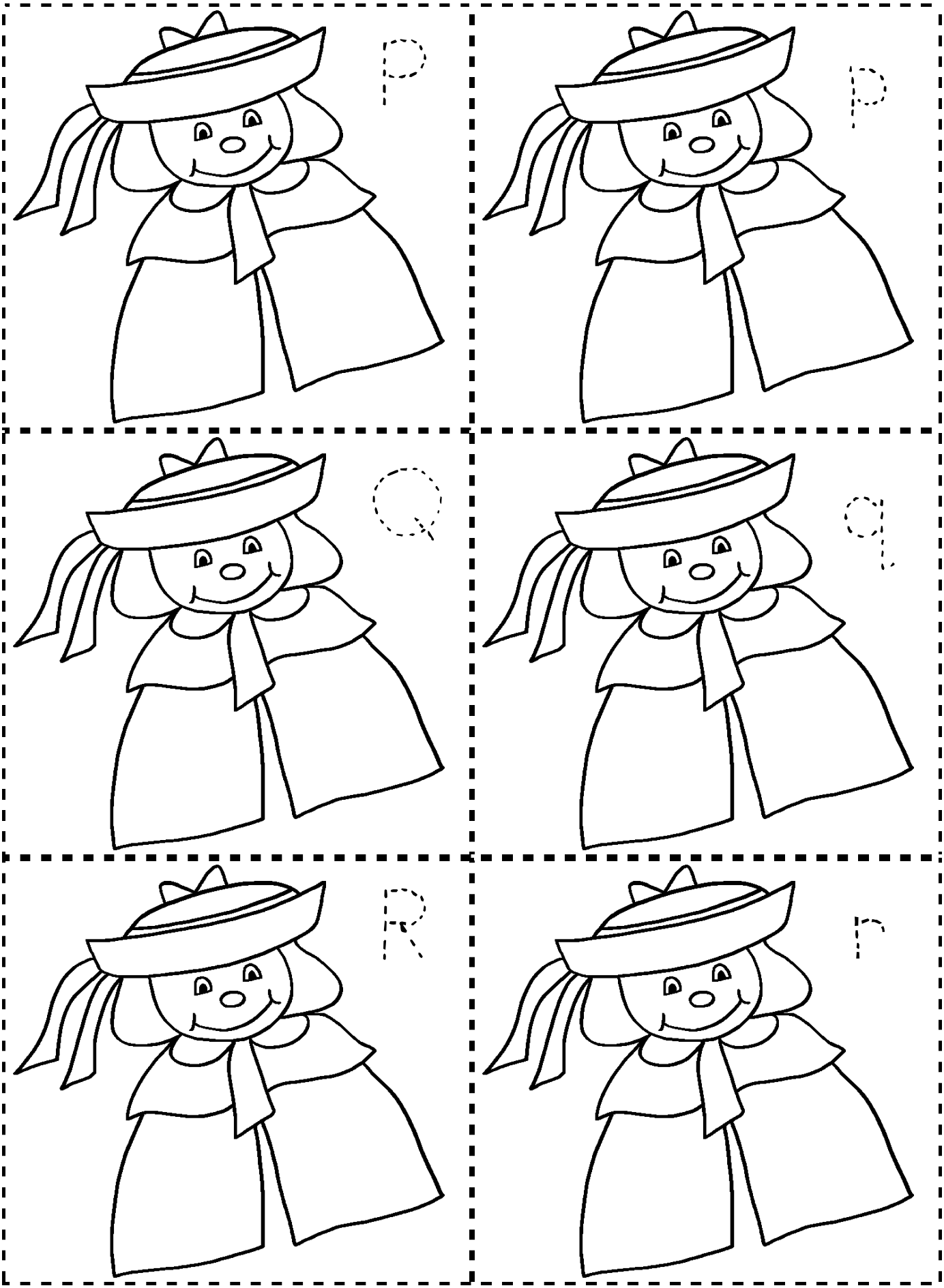

Created for Teachers' Bags, Books, and Beyond by lovetwoteach.com

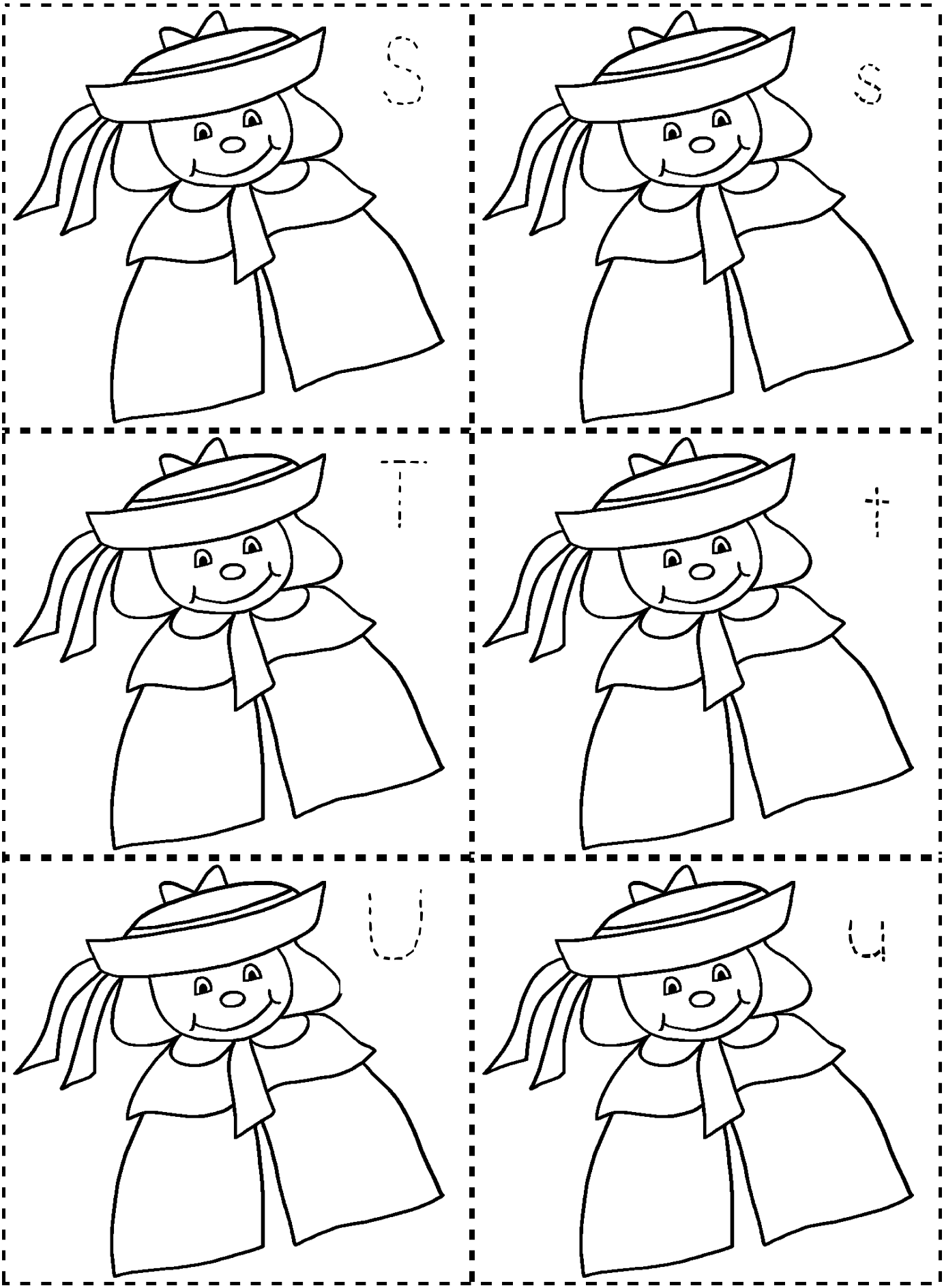

Created for Teachers' Bags, Books, and Beyond by lovetwoteach.com

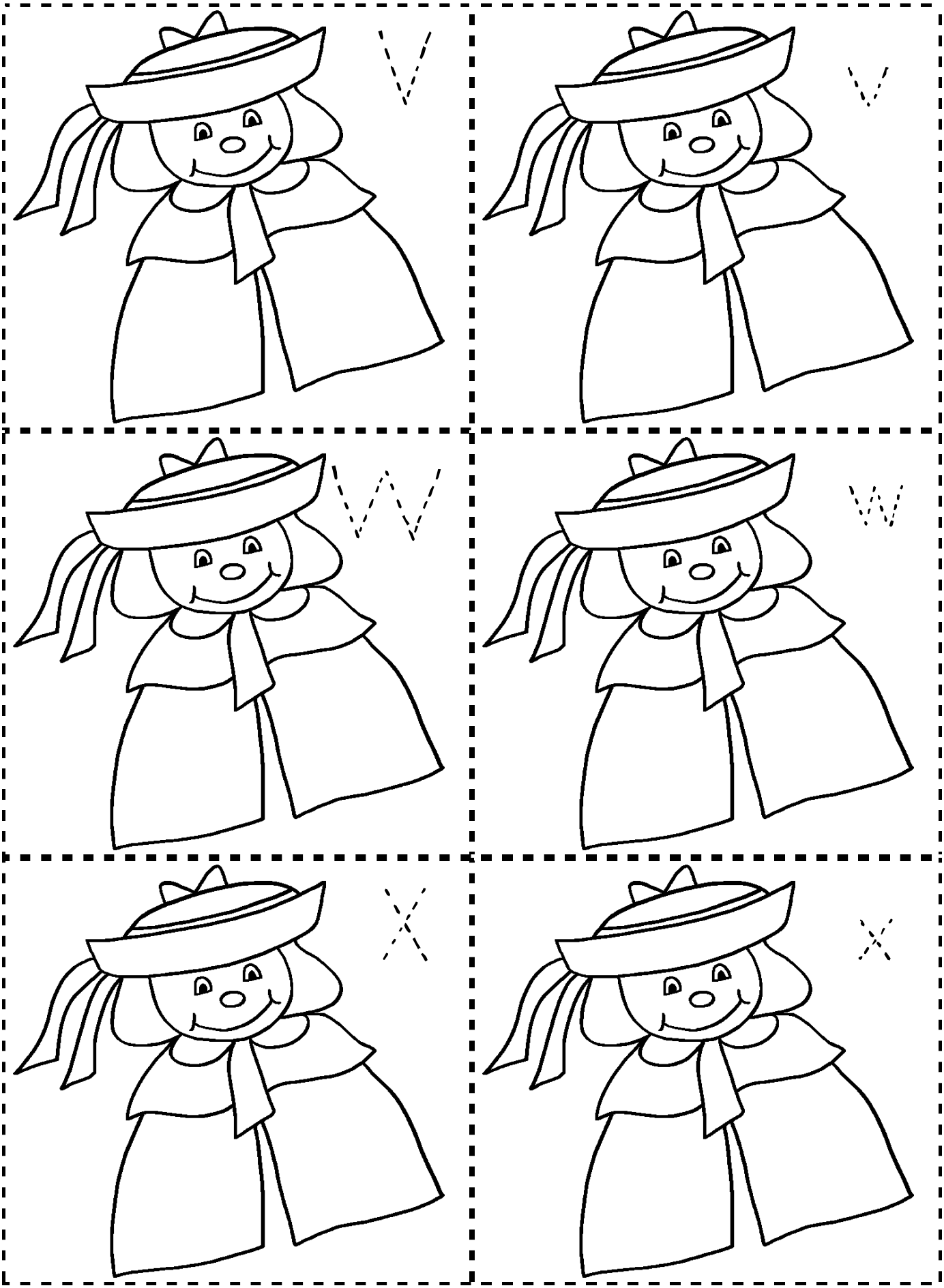

Created for Teachers' Bags, Books, and Beyond by lovetwoteach.com

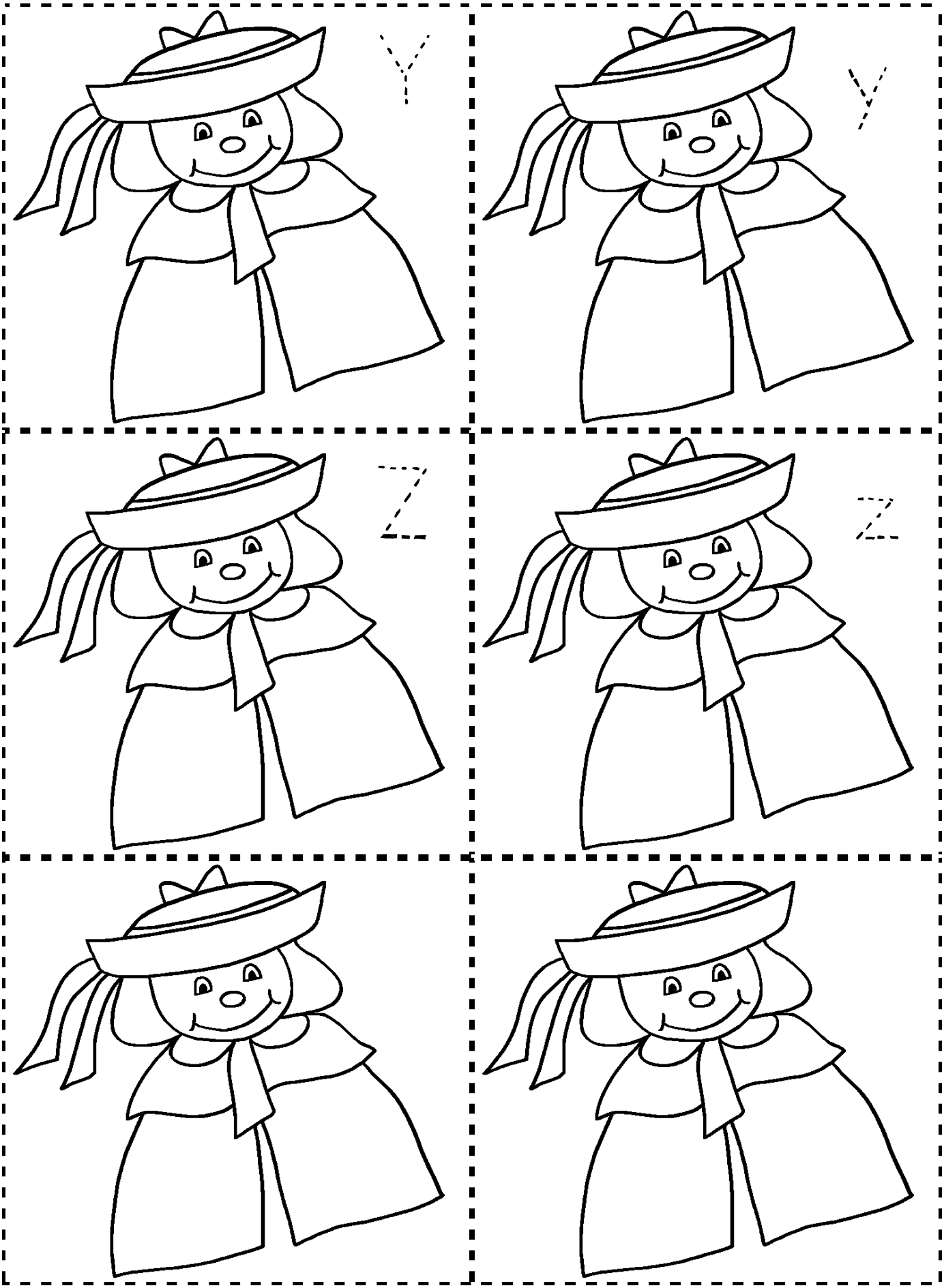

Created for Teachers' Bags, Books, and Beyond by lovetwoteach.com

Name: _____ Date: _____

Draw the hands to match the analog time.

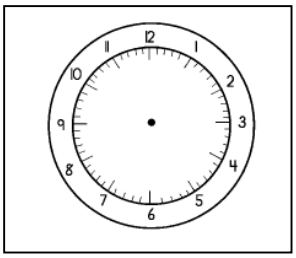

12:00

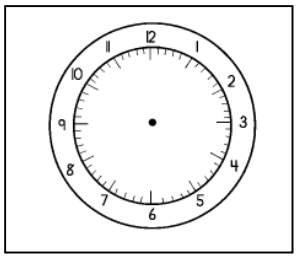

6:00

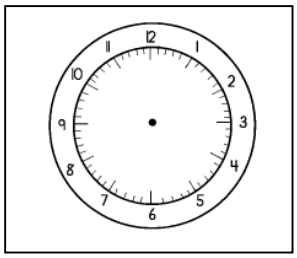

8:00

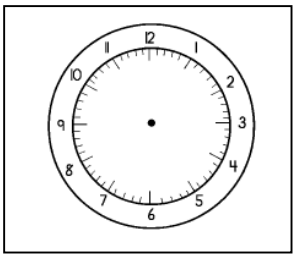

9:00

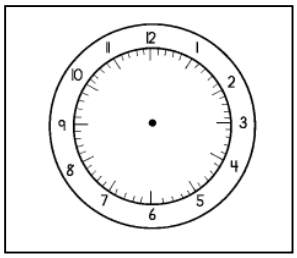

1:00

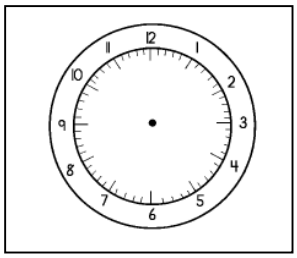

4:00

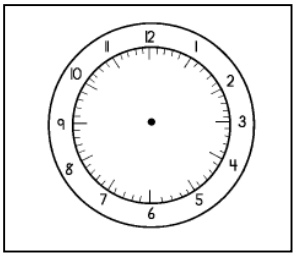

3:00

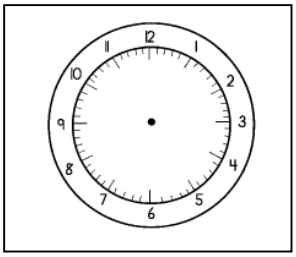

7:00

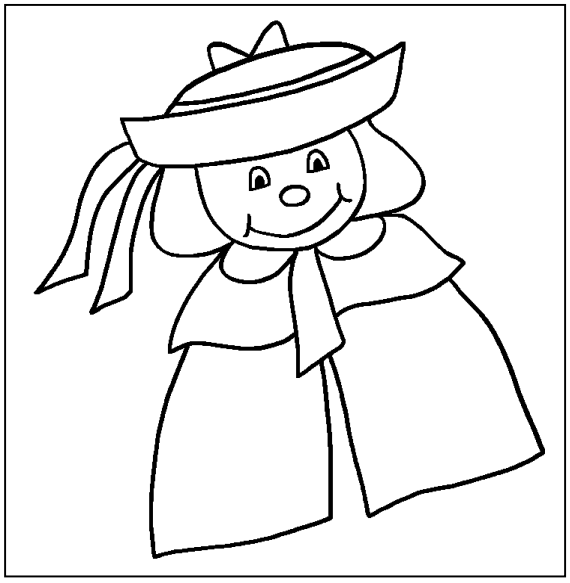

Created for Teachers' Bags, Books, and Beyond by lovetwoteach.com

Name: _____ Date: _____

Write a story about your adventures with Madeline!

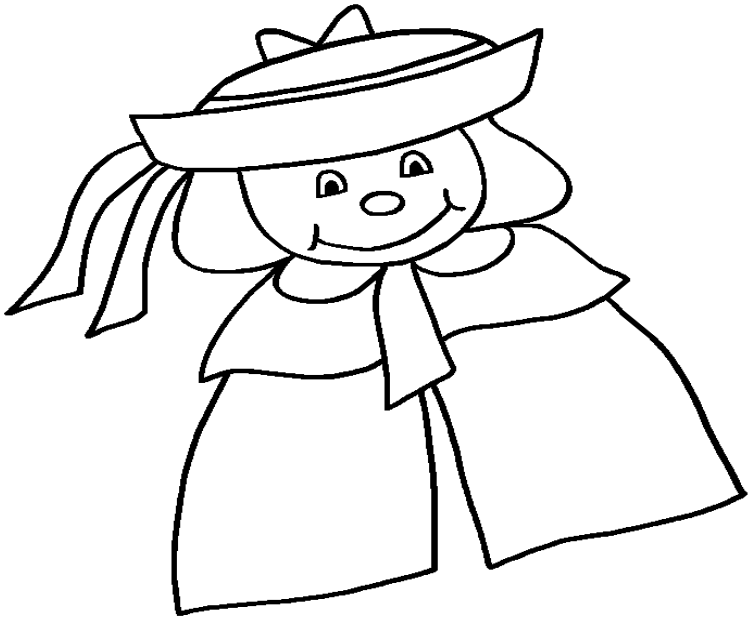

Name: _____ Date: _____

Title of Story: _____

Author: _____

Story Map

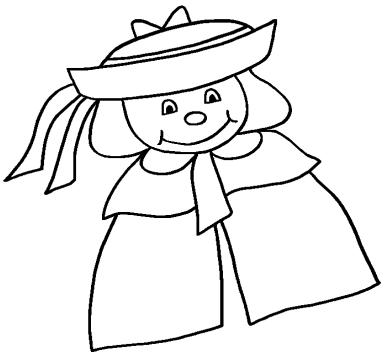

Main Characters

Setting

Problem of Story

A Story Event

How the Problem Is Solved

The Ending

Created for Teachers' Bags, Books, and Beyond by lovetwoteach.com

Name: _____

Subtraction Facts

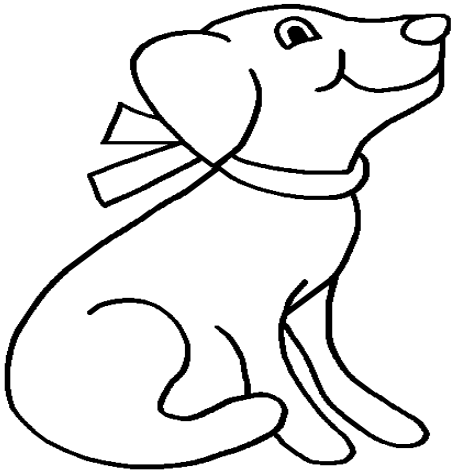

13 – 5 =	12 – 10 =	17 – 5 =
16 – 12 =	4 – 12 =	15 – 3 =
25 – 4 =	22– 10 =	18 – 2 =
14 – 4 =	15 – 5 =	16 – 7 =
15 – 4 =	13 – 5 =	19 – 6 =
20 – 5=	12 – 6 =	
18 – 2 =	10 – 5 =	

Created for Teachers' Bags, Books, and Beyond by lovetwoteach.com

Name: _____ Date: _____

I Didn't Know That!!!

Describe one fact that you learned through your study of Madeline. It can be a fact you learned in class or through the activities in your take home bag. Write that fact at the bottom of the page and illustrate your work below.

Illustrate your fact:

Write your fact:

eated for Teachers' Bags, Books, and Beyond by lovetwoteach.com

Name: _____ Date: _____

Addition Facts

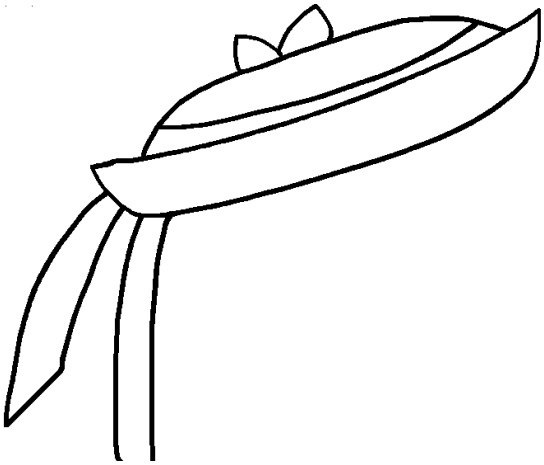

13 + 3 =	14 + 10 =	17 + 3 =
16 + 12 =	4 + 12 =	15 + 3 =
25 + 4 =	22+ 10 =	18 + 2 =
14 + 4 =	15 + 5 =	16 + 7 =
15 + 4 =	13 + 2 =	19 + 1 =
20 + 5=	12 + 6 =	
18 + 2 =	10 + 5 =	

Created for Teachers' Bags, Books, and Beyond by lovetwoteach.com

Name: _____ Date: _____

Put the words from the stories of Madeline in alphabetical order.

Madeline
Eiffel Tower
Genevieve
Pepito
France
Paris
Danielle

1. _____
2. _____
3. _____
4. _____
5. _____
6. _____
7. _____
8. _____

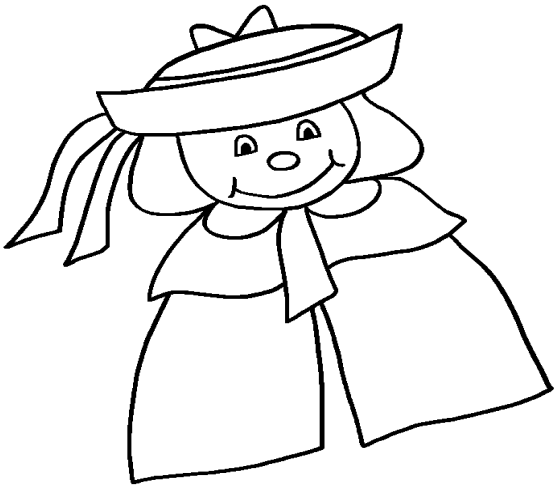

Created for Teachers' Bags, Books, and Beyond by lovetwoteach.com

Name: _____ Date: _____

Words Related to Madeline

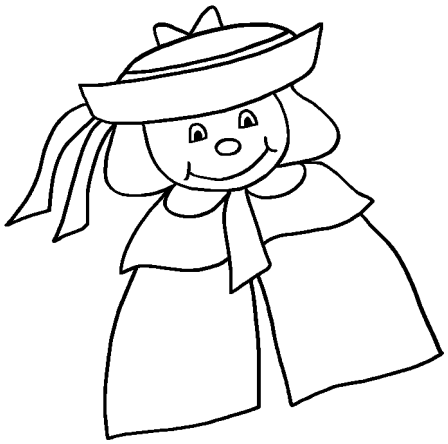

Created for Teachers' Bags, Books, and Beyond by lovetwoteach.com