Where the Wild Things Are...

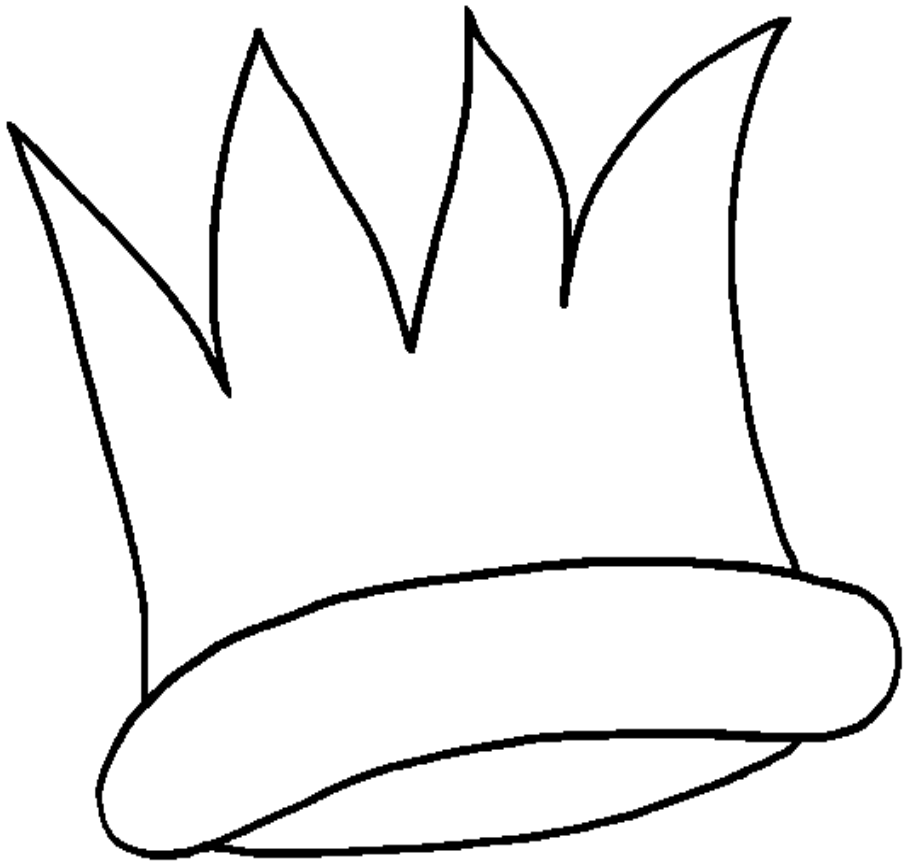

Teachers' Bags, Books and Beyond

Name: _____

Addition Facts

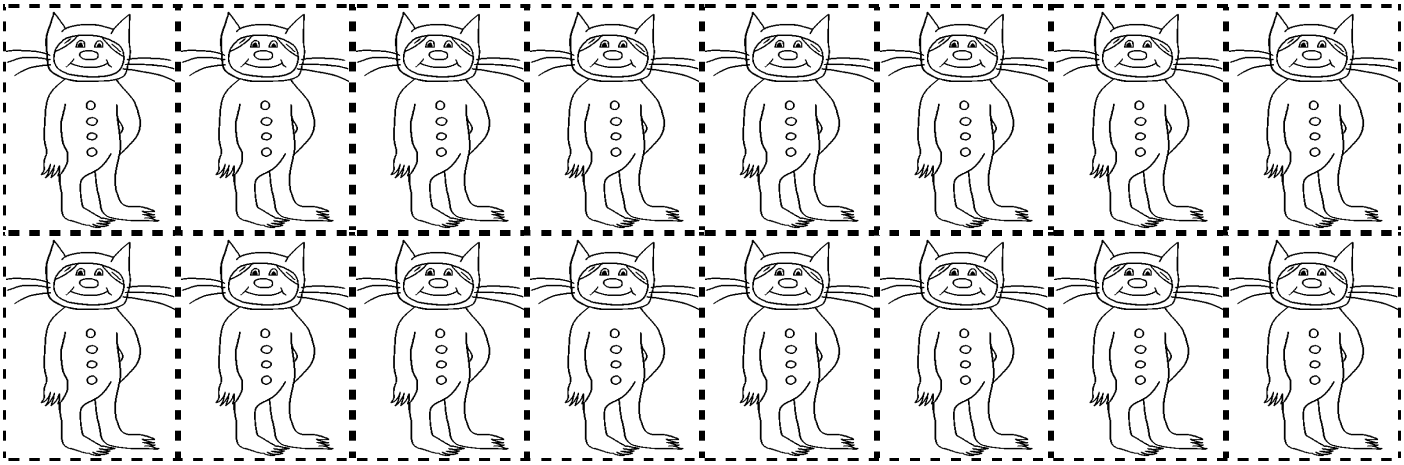

Cut out Max to help you find the answers!

6 + 3 =	4 + 4 =	4 + 3 =
4 + 2 =	5 + 5 =	7 + 3 =
5 + 3 =	7+ 2 =	8 + 2 =
4 + 3 =	6 + 3 =	9 + 1 =
2 + 5 =	4 + 3 =	8 + 2 =

Name: _____ Date: _____

Draw the hands on the clock to match the time.

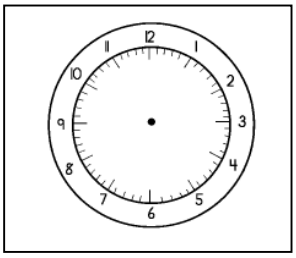

10:00

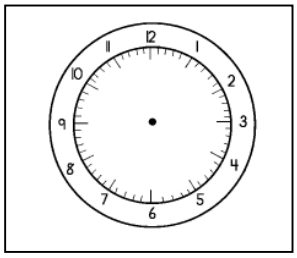

11:00

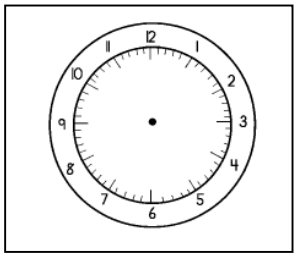

4:00

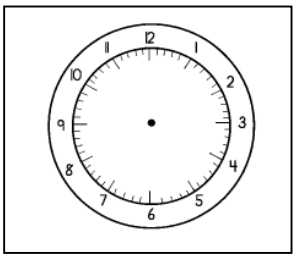

8:00

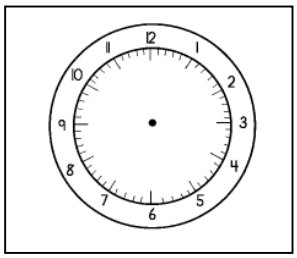

3:00

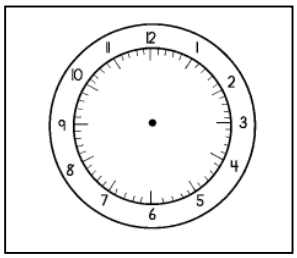

6:00

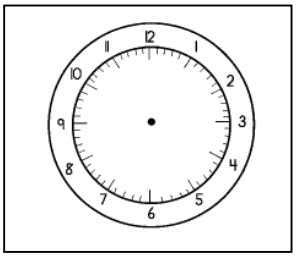

12:00

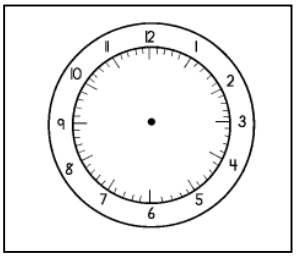

4:00

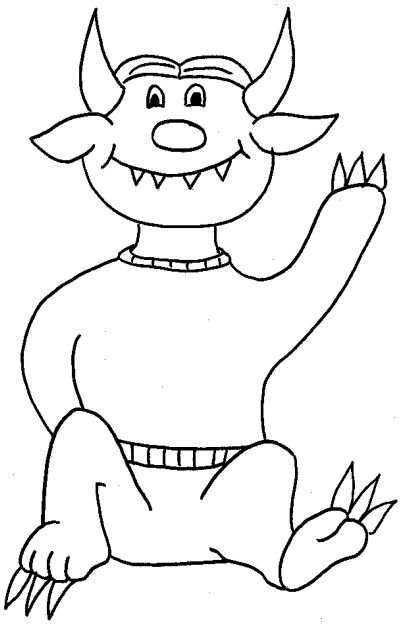

Name: _____

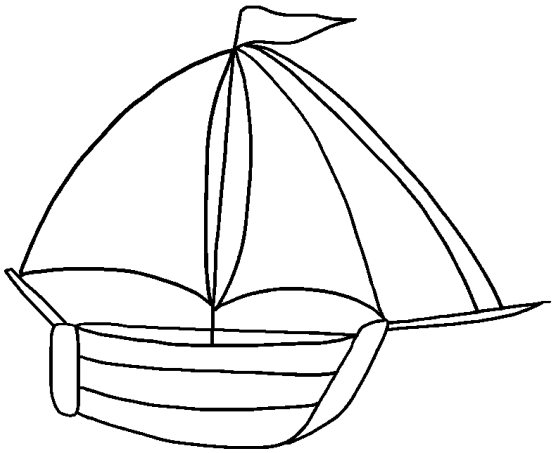

Subtraction Facts

10 – 5 =	15 – 10 =	5 – 5 =
15 – 12 =	13 – 12 =	10 – 9 =
18 – 4 =	13– 10 =	14 – 2 =
14 – 4 =	15 – 5 =	17 – 7 =
15 – 4 =	16 – 5 =	8 – 6 =
20 – 5=	10 – 6 =	
16 – 2 =	19 – 5 =	

Name: _____ Date: _____

Addition Facts

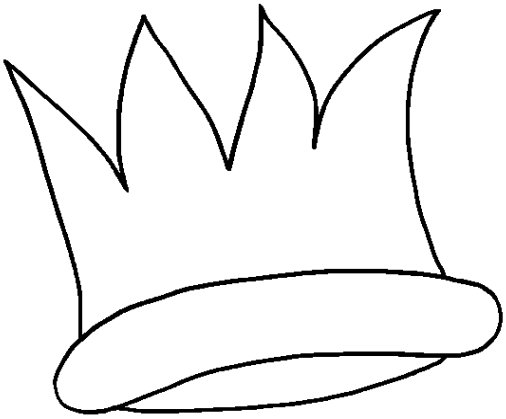

13 + 3 =	10 + 10 =	15 + 3 =
12 + 12 =	18 + 12 =	16 + 3 =
24 + 4 =	20+ 10 =	13 + 2 =
15 + 4 =	15 + 5 =	16 + 7 =
18 + 4 =	14 + 2 =	18 + 5 =
21 + 5=	18 + 6 =	
18 + 2 =	10 + 5 =	

Name: _____

Where the Wild Things Are

Draw a picture about your favorite part of the book, Where the Wild Things Are.

Write about your favorite part from the book.

Name: _____

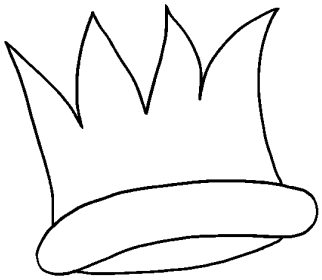

Telling Time

Draw the hands on the clock to match the time.

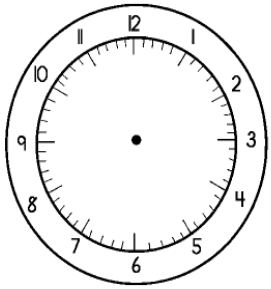

6:30

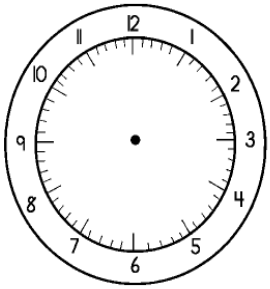

3:15

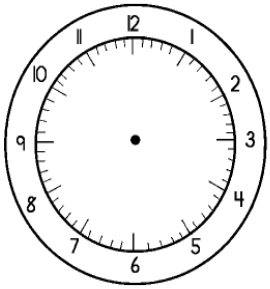

4:15

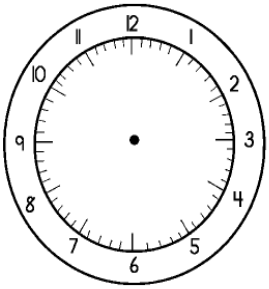

12:45

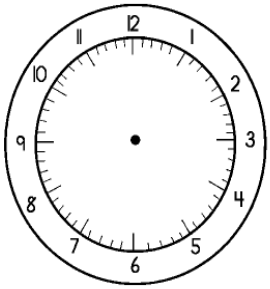

1:50

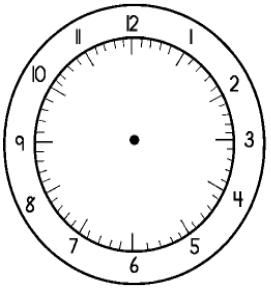

7:30

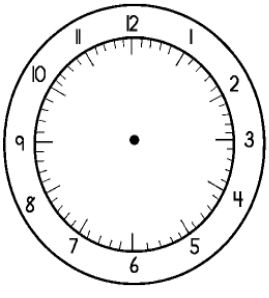

5:20

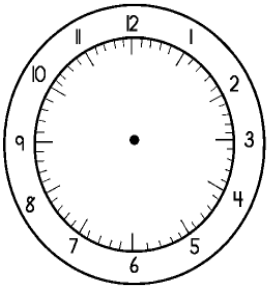

10:45

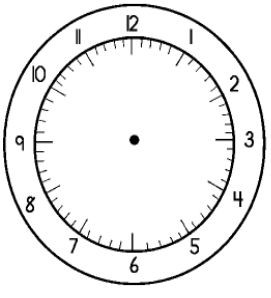

8:45

Name: _____

Subtraction Facts

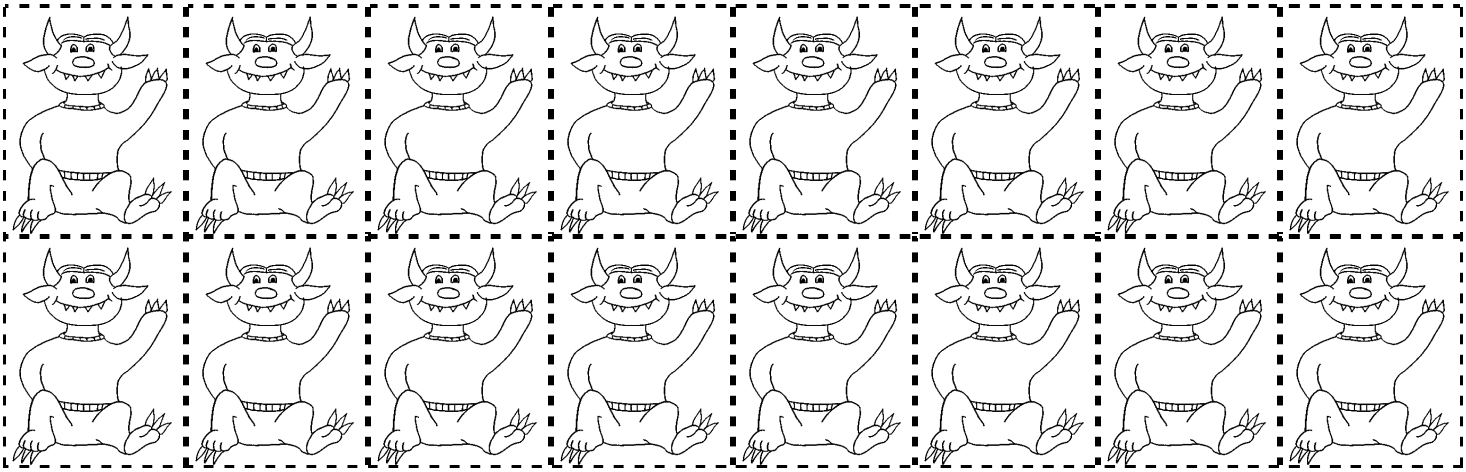

Cut out The Wild Thing to help you find the answers!

10 – 3 =	15 – 1 =	12 – 2 =
4 – 2 =	8 – 5 =	9 – 3 =
6 – 4 =	5– 5 =	6 – 3 =
10 – 4 =	4 – 3 =	8 – 7 =
10– 5 =	9 – 3 =	8 – 3 =

Name: _____ Date: _____

Where the Wild Things Are

Do you think Max will ever see the Wild Things again? Write a story about what you think.

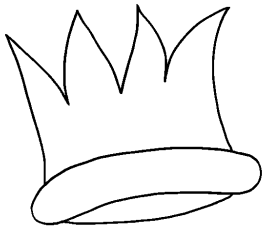

Illustrate your story:

Write your story:

Name: _____

Addition Word Problems

Solve the addition word problems. Show your work in the box!

1. Max saw 4 Wild Things. Then he saw 4 more Wild Things. How many Wild Things did Max see in all?

2. 5 Wild Things saw Max get off the boat. 2 Wild Things hid behind a tree. How many did Max see when he got off the boat?

3. Max had to stay in his room for 15 minutes. He went on his adventure for 8 minutes. How much longer does he have to stay in his room?

4. Max was playing with 13 Wild Things. 5 Wild Things had to go to bed. How many Wild Things are left to play with?

Name: _____ Date: _____

Put the words related to Where the Wild Things Are, in alphabetical order.

Wild Things
Max
boat
crown
bedroom

1. _____
2. _____
3. _____
4. _____
5. _____
6. _____

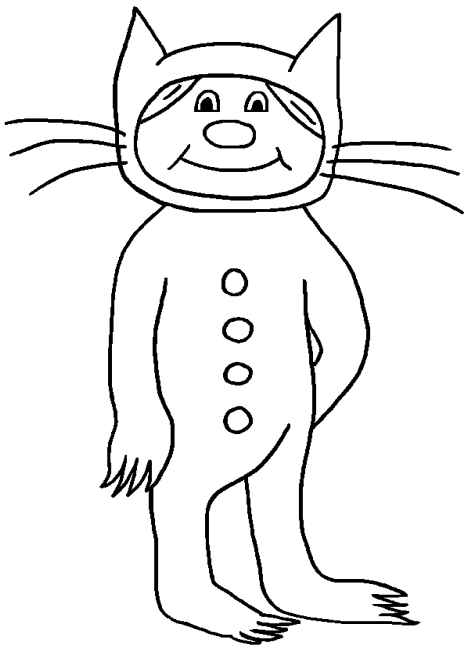

Wild Things

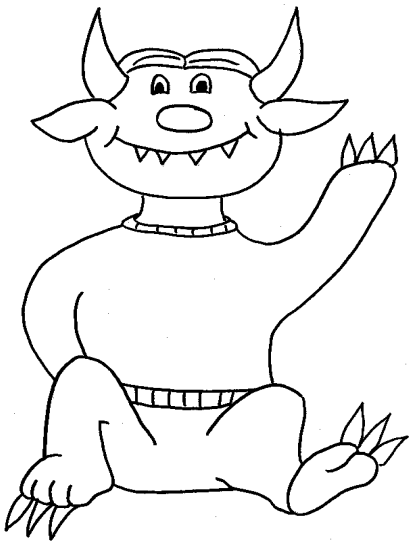

By: _____

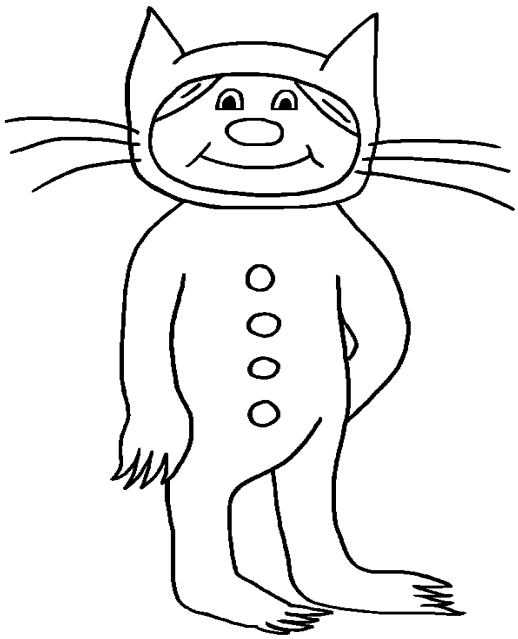

I see Max.

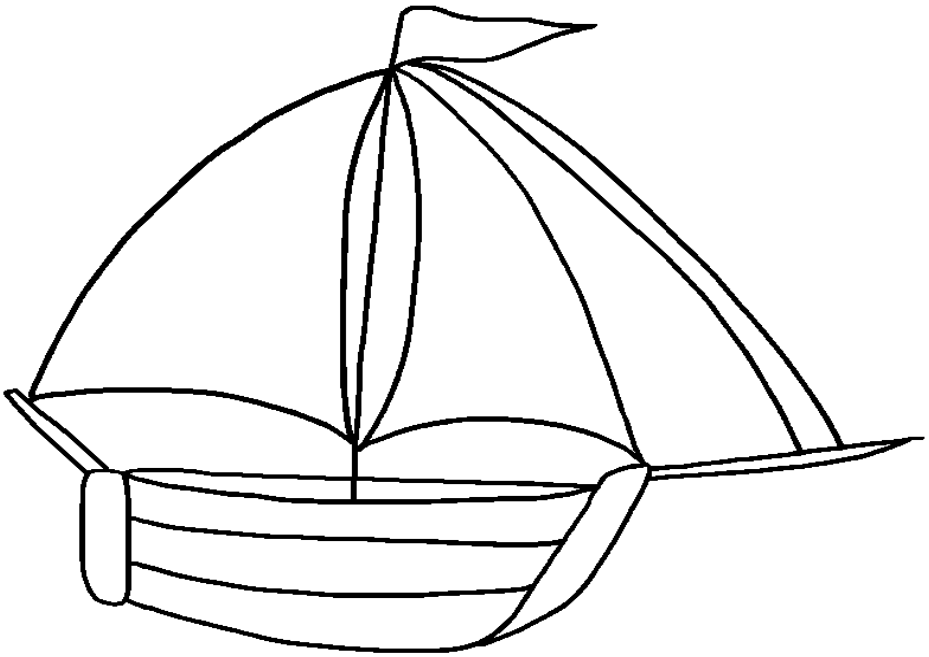

I see a boat.

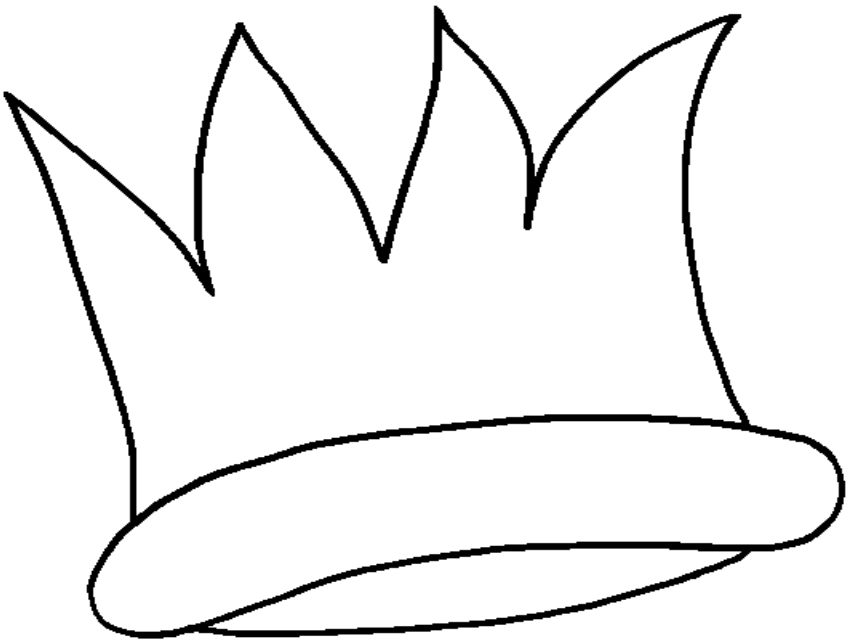

I see a crown.

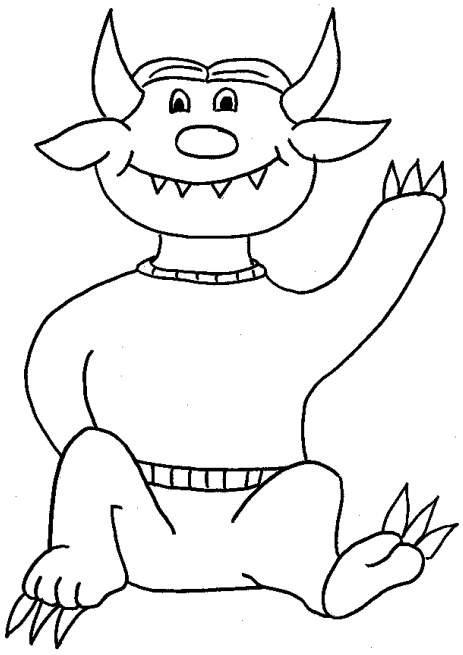

I see a Wild Thing!

Wild Things

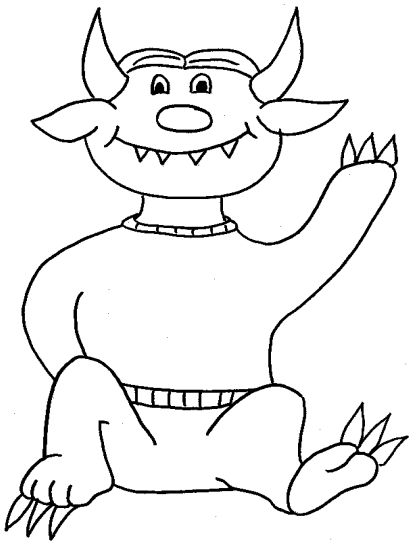

By: _____

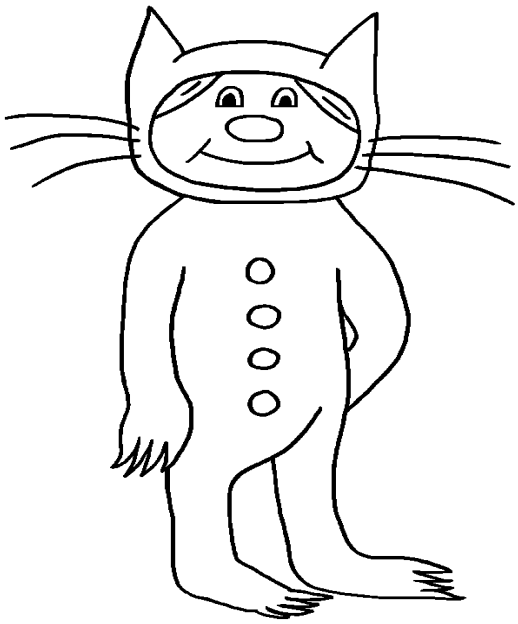

I see Max.

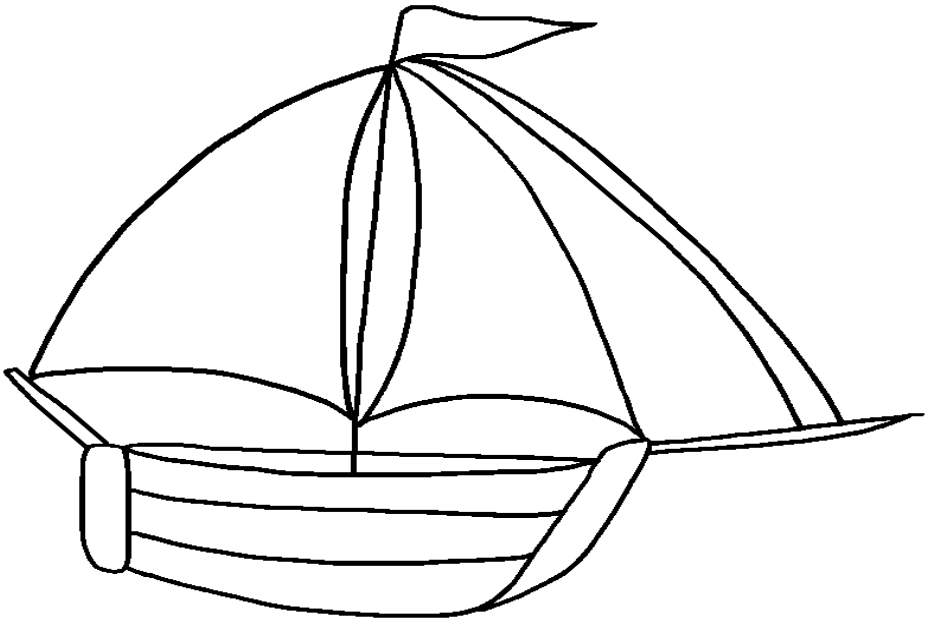

I see a boat.

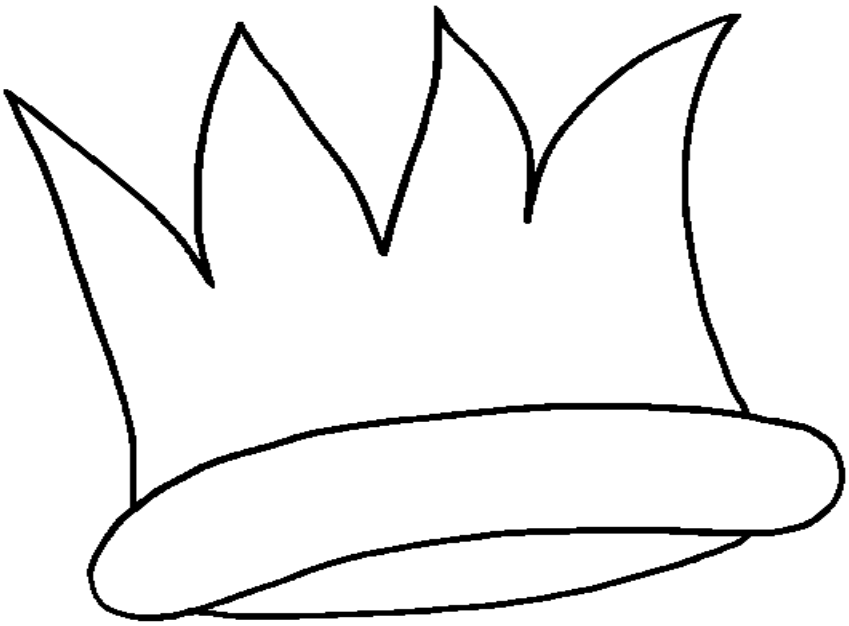

I see a crown.

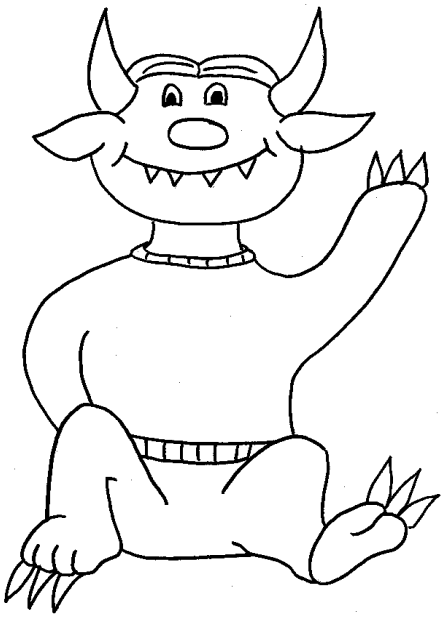

I see a Wild Thing!

Name: _____ Date: _____

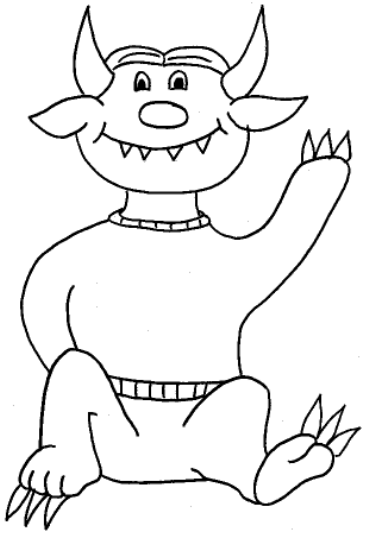

Words Related Where the Wild Things Are